Hangi grupta daha fazla robot var ?

Daha fazla robot olan grubu daire içine alın.

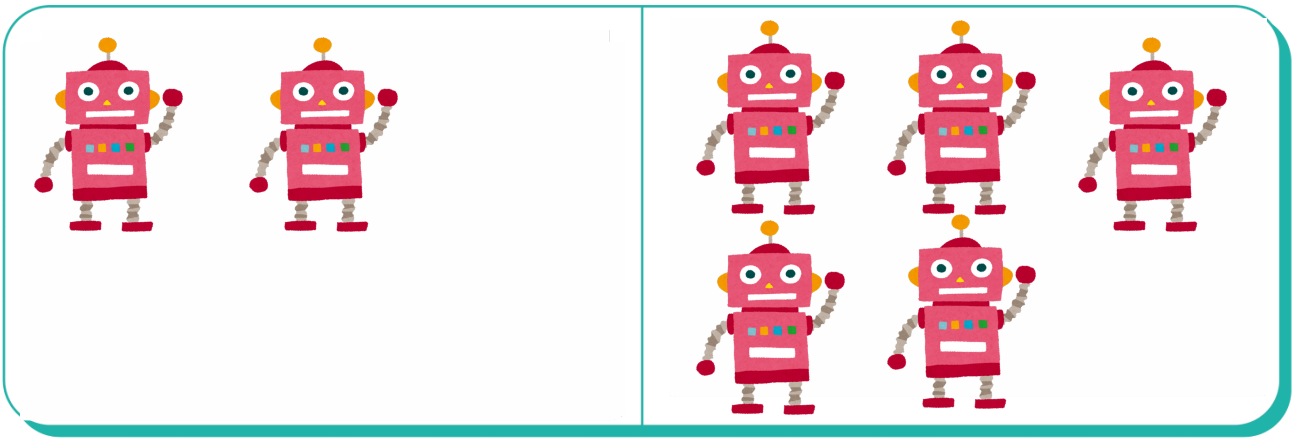

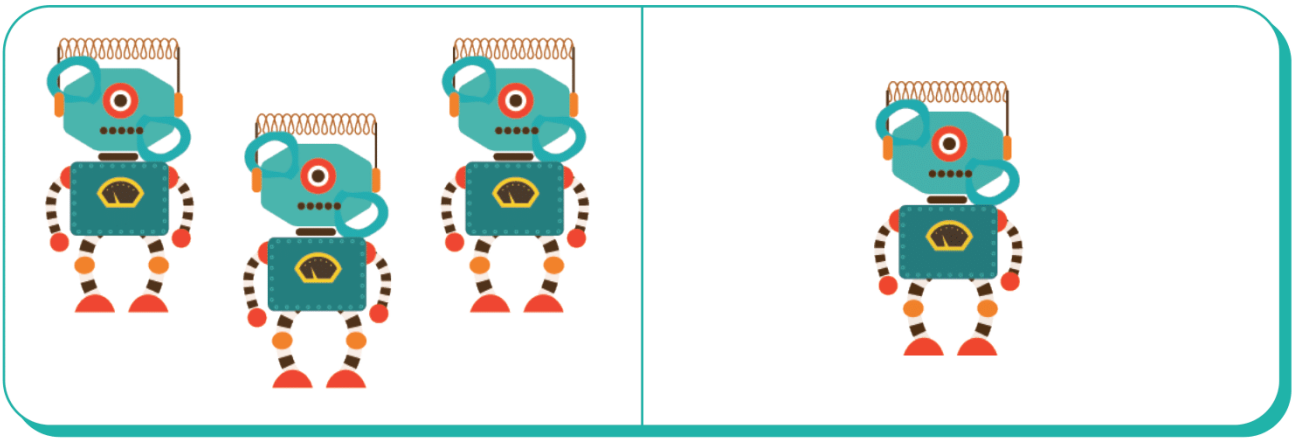

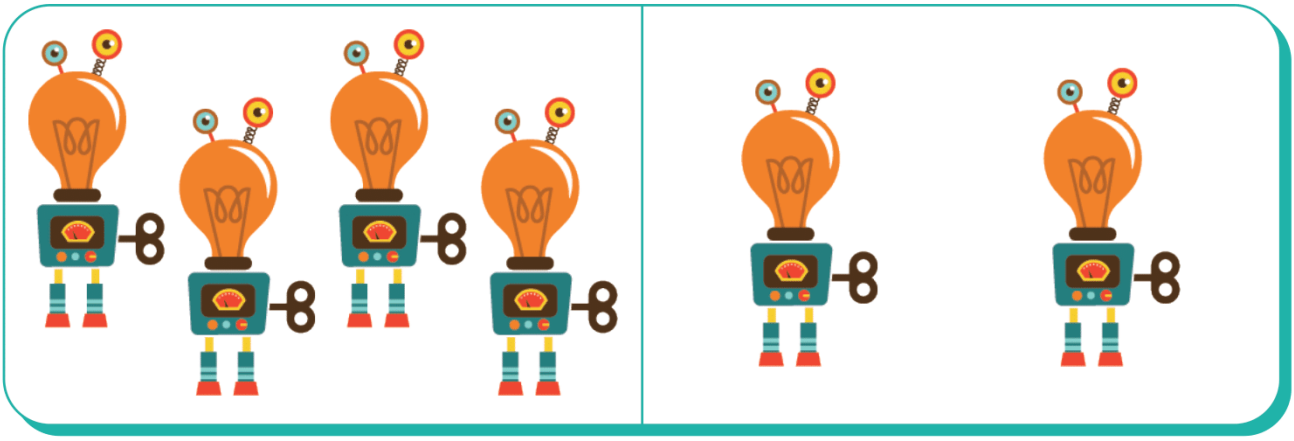

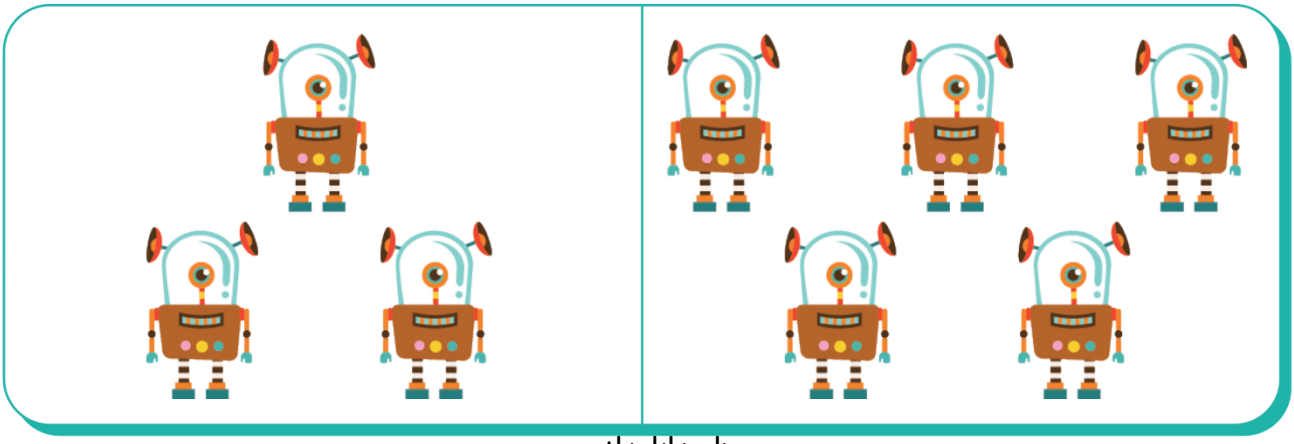

Daha fazla kelebek olan grubu daire içine alın.

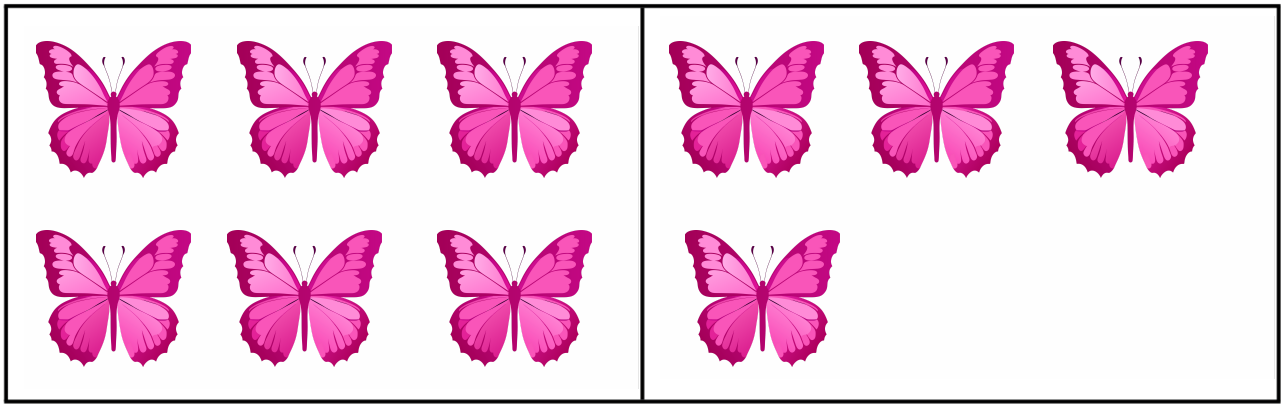

Daha fazla futbol topu olan grubu daire içine alın.

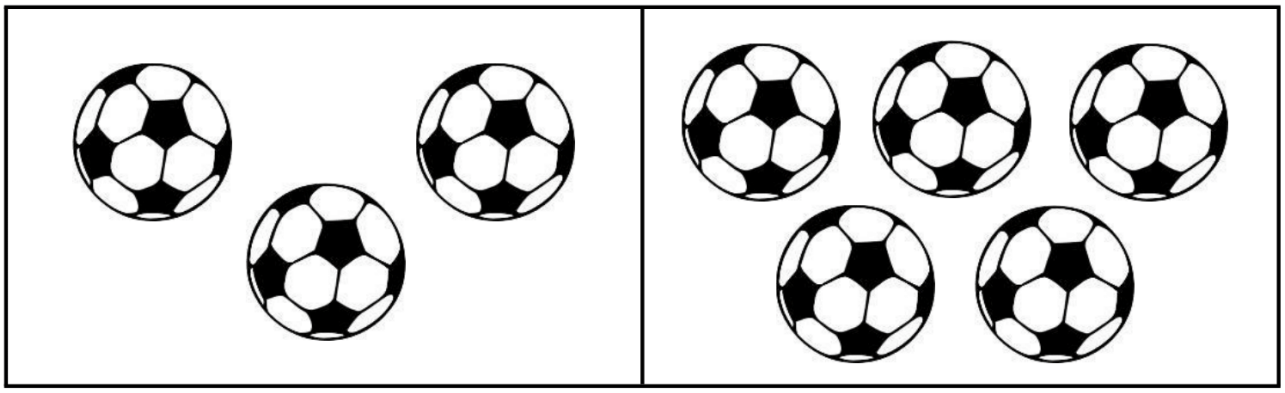

Daha az keki olan grubu daire içine alın.

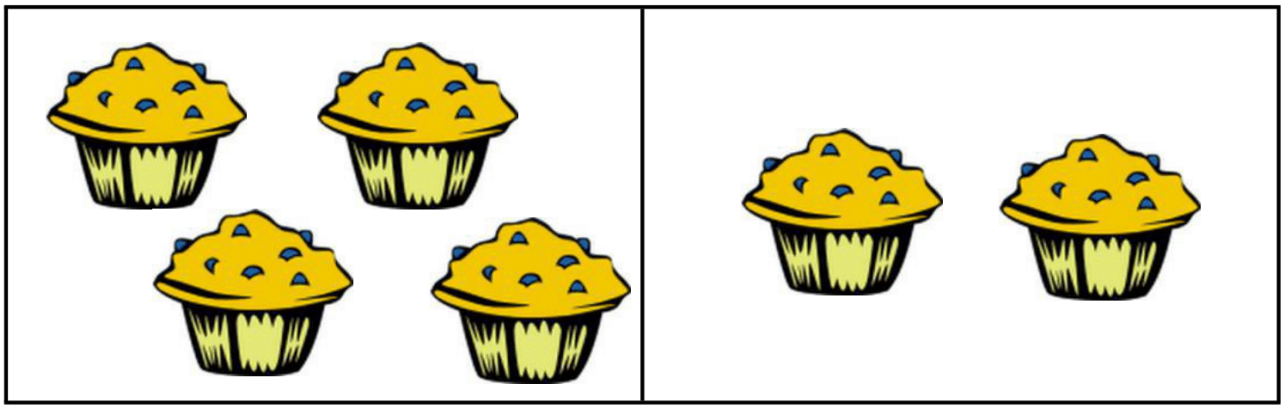

Daha az tenis topu olan grubu daire içine alın.

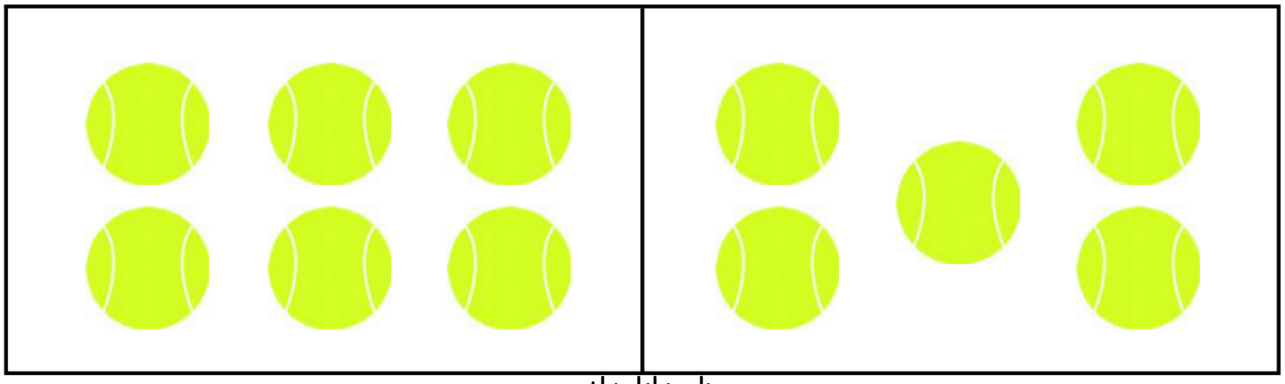